Name : _____ Score : _____

Measuring Weight

Measure the weight of each object.

1)

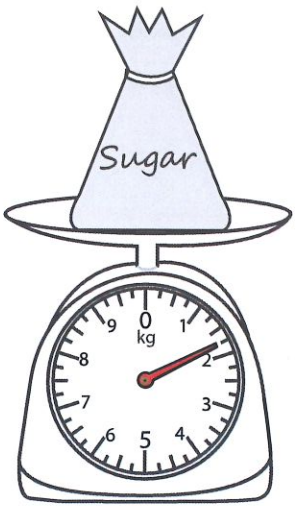

_____ kg

2)

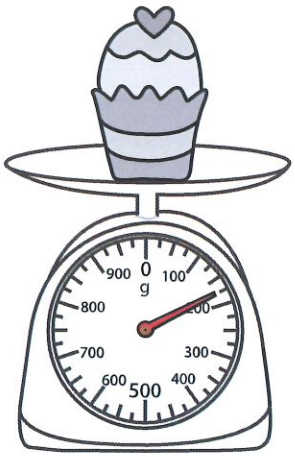

_____ g

3)

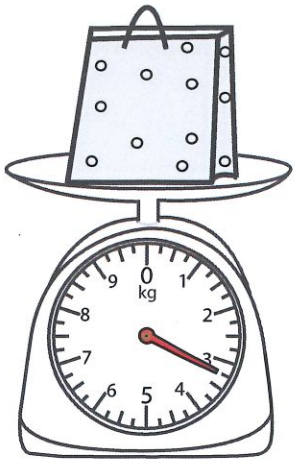

_____ kg

4)

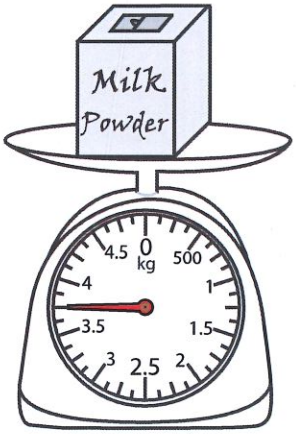

_____ kg

5)

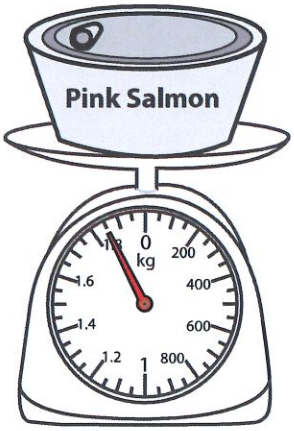

_____ kg

6)

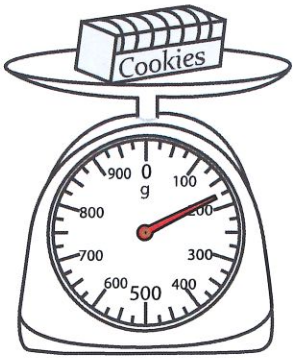

_____ g

7)

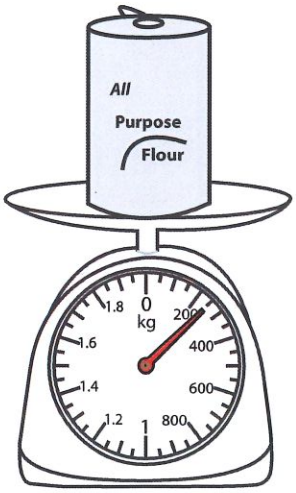

_____ g

8)

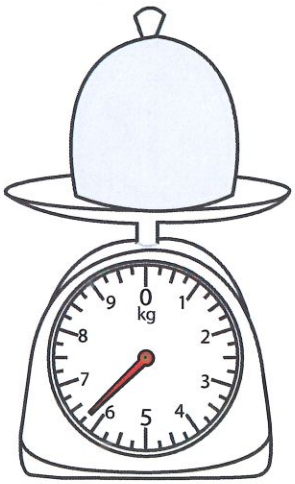

_____ kg

9)

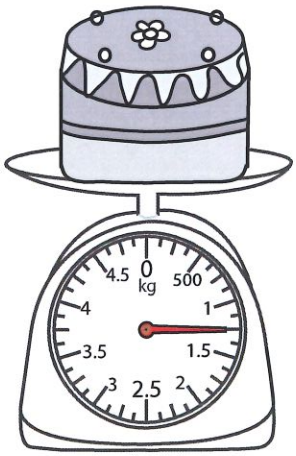

_____ kg

Printable Math Worksheets © www.mathworksheets4kids.com